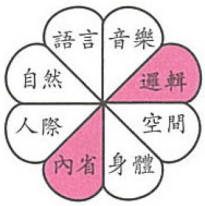

洗手

請按洗手的程序貼上 1，2，3，4。

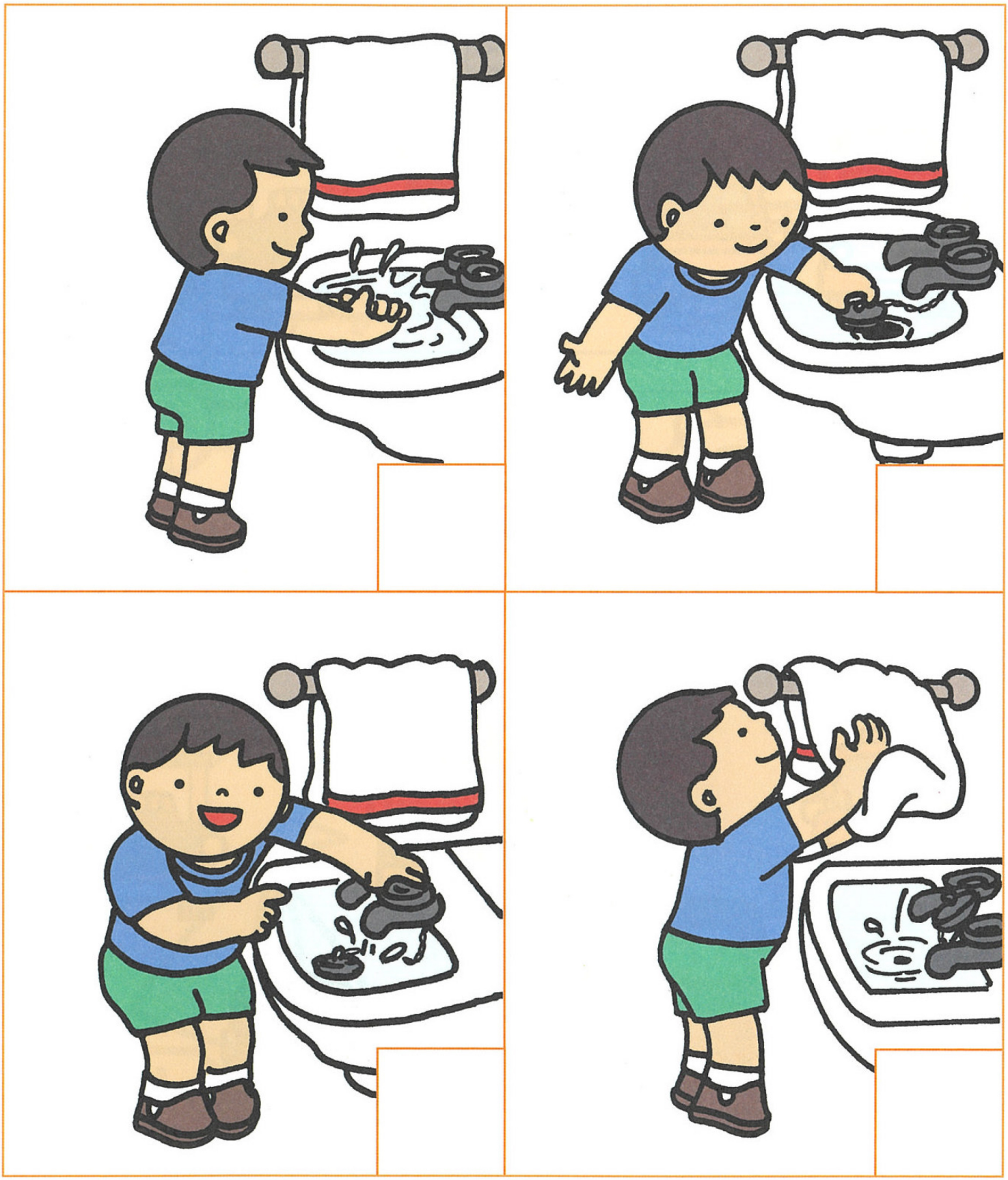

晶晶教育出版社

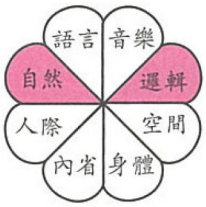

水的用途

下面的人正在做甚麼呢？請你說說看。

他們所做的事情需要水嗎？

請把需要水的事情，用線與「水」字連起來。

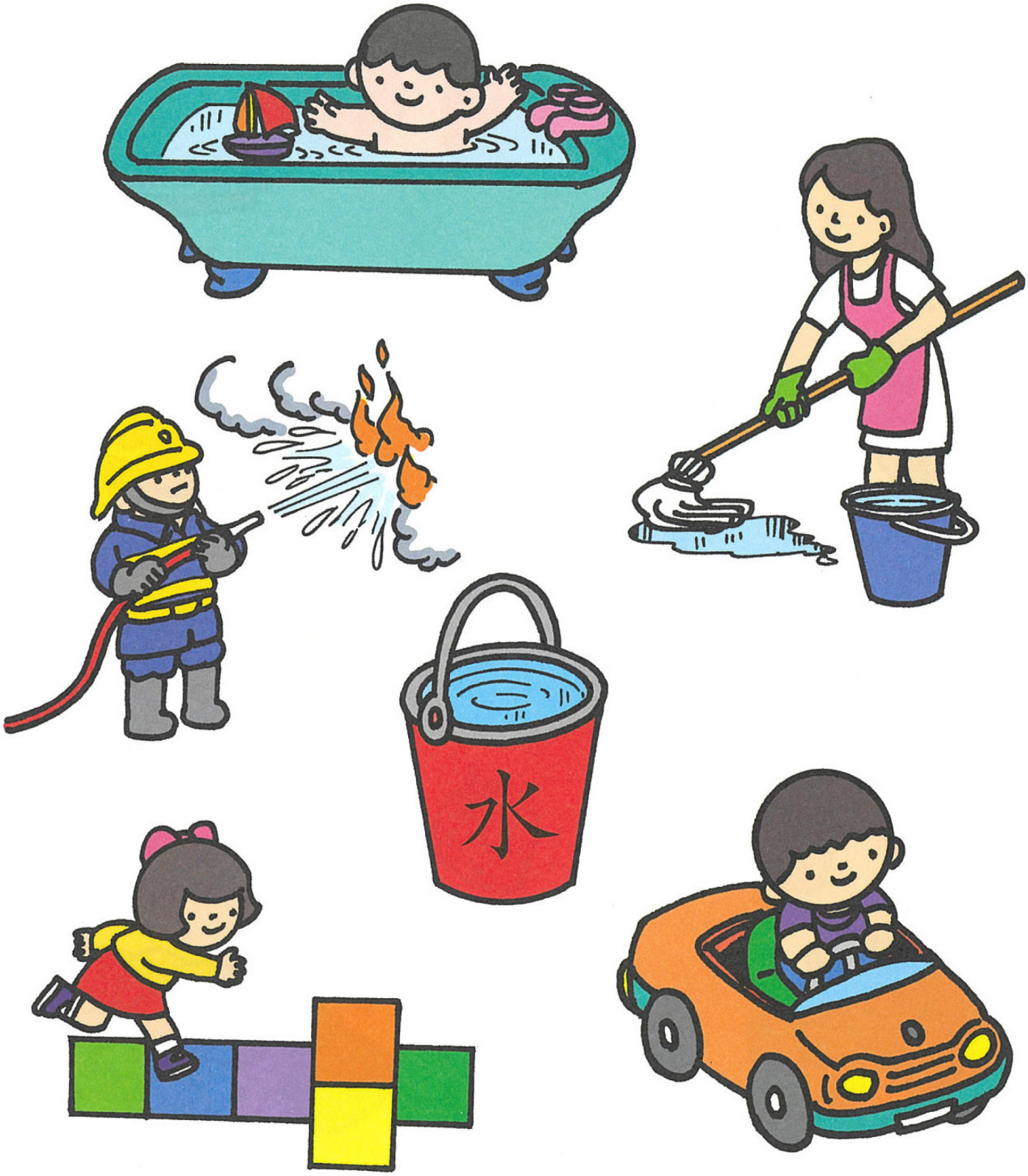

晶晶教育出版社

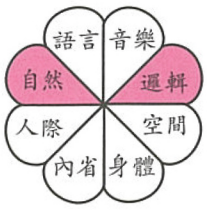

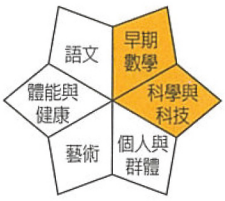

水的用途

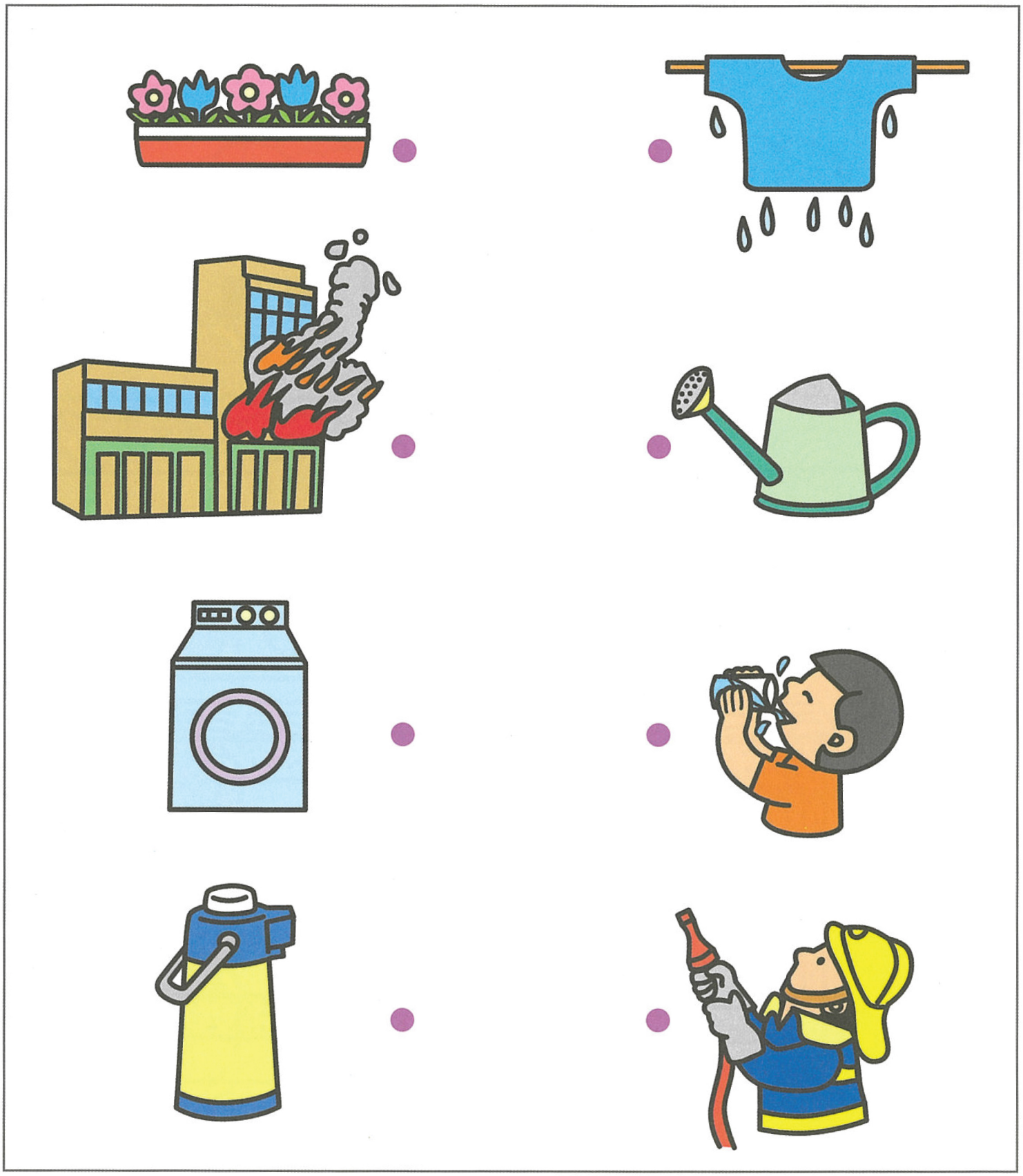

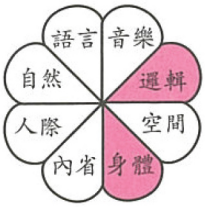

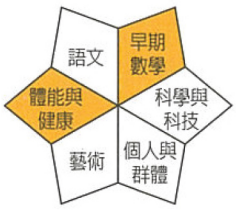

水的用途很多，請你用線把左邊和右邊有關係的圖畫連起來。

9以內的減法

請算一算下列的算式，然後寫上答案及把應減去的物件刪去。

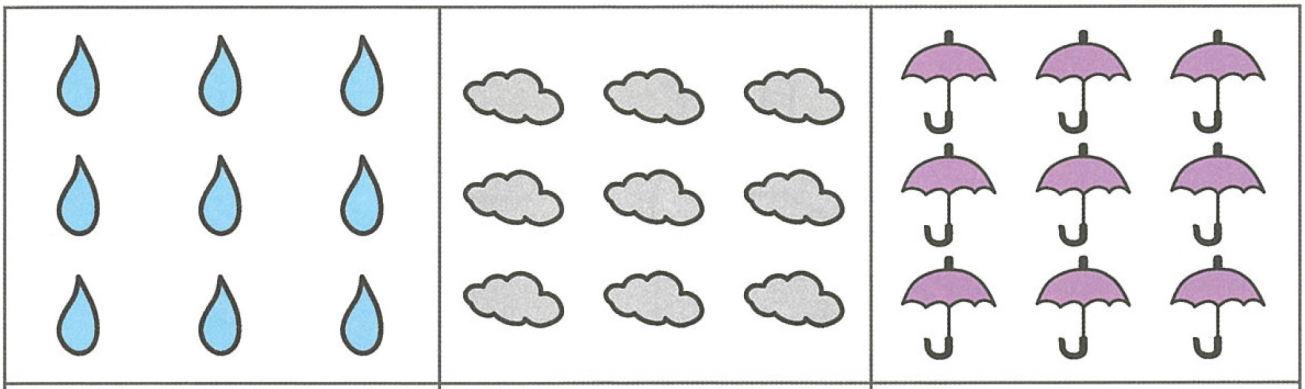

9－2＝　　9－7＝　　9－1＝

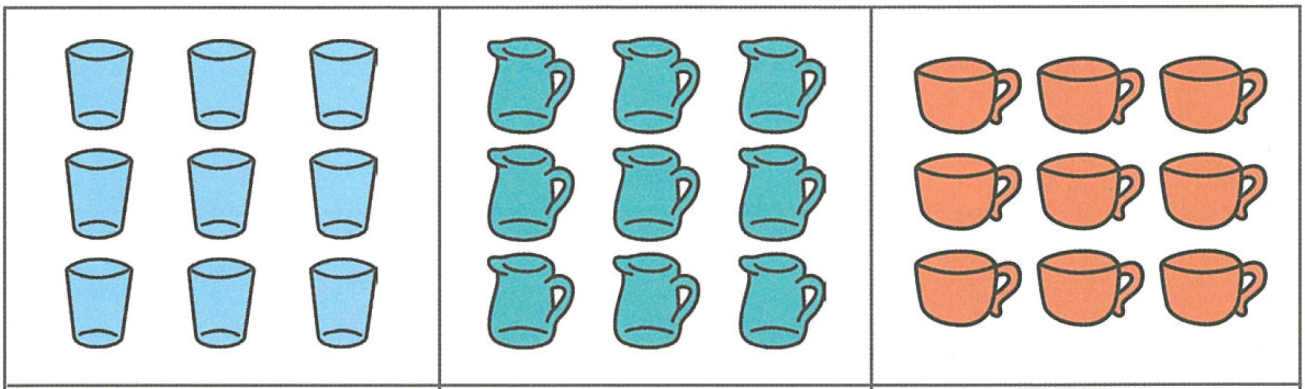

9－6＝　　9－4＝　　9－9＝

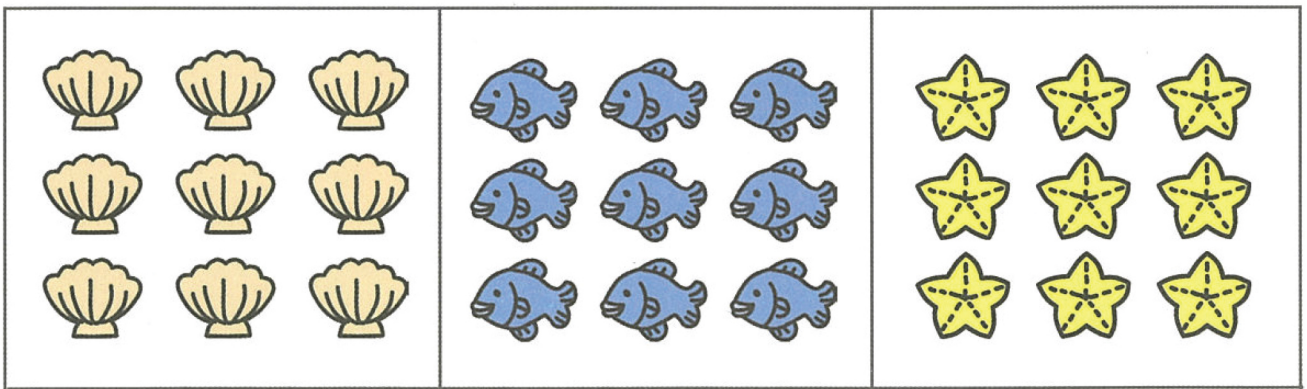

9－5＝　　9－8＝　　9－3＝